**Semester 1 Examination, 2020**

**Question/Answer Booklet**

# COMPUTER SCIENCE ATAR Year 11
# Unit 1 SAMPLE SEMESTER I EXAM PAPER

Student full Name: _____

Student Number: ☐☐☐☐☐☐☐

Date of Examination _____

Teacher's Name: Ms Wana Radzi

## Time allowed for this paper

Reading time before commencing work: 10 minutes
Working time for paper: 2.5 hours

## Materials required/recommended for this paper

***To be provided by the supervisor***
This Question/Answer Booklet

***To be provided by the candidate***
Standard items: pens, pencils, eraser, correction fluid/tape, ruler, highlighters

Special items: non-programmable calculators satisfying the conditions set out by the School Curriculum and Standards Authority for this course

## Important note to candidates

No other items may be taken into the examination room. It is **your** responsibility to ensure that you do not have any unauthorised notes or other items of a non-personal nature in the examination room. If you have any unauthorised material with you, hand it to the supervisor **before** reading any further.

SAMPLE

## Structure of this paper

| Section | Number of questions available | Number of questions to be answered | Suggested working time (minutes) | **Marks available** | Percentage of exam |
|---|---|---|---|---|---|
| Section One: Short Answer | 17 | 17 | 70 | **50** | 45 |
| Section Two: Extended answer | 7 | 7 | 80 | **60** | 55 |
| | | | **Total** | **110** | 100 |

## Instructions to Candidate

1. Answer the questions according to the following instructions.

   Section One and Two: Write your answers in this Question/Answer Booklet.

2. When calculating numerical answers, show your working or reasoning clearly unless instructed otherwise.

3. You must be careful to confine your responses to the specific questions asked and to follow any instructions that are specific to a particular question.

4. Spare pages are included at the end of this booklet. They can be used for planning your responses and/or as additional space if required to continue an answer.
   - Planning: If you use the spare pages for planning, indicate this clearly at the top of page.
   - Continuing an answer: If you need to use the space to continue an answer, indicate in the original answer space where the answer is continued, i.e. give the page number. Fill in the number of the question(s) that you are continuing to answer at the top of the page.

SAMPLE

## SECTION ONE – SHORT ANSWER (50 MARKS)

**Question 1.** **(6 marks)**

Name each of the following devices, and state whether it is an input or output device.

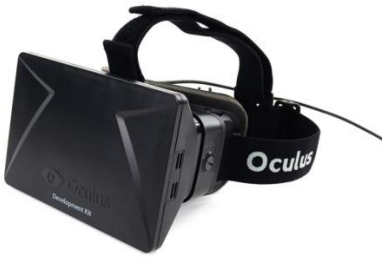


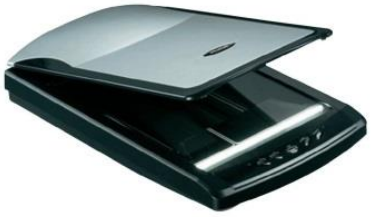

**Name** **Device Type** **Name** **Device Type**

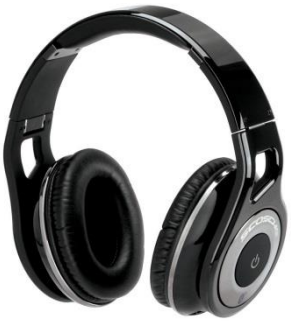

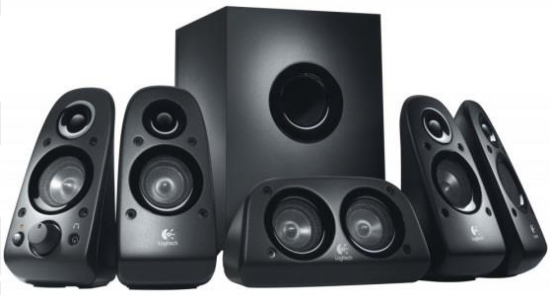

**Name** **Device Type** **Name** **Device Type**

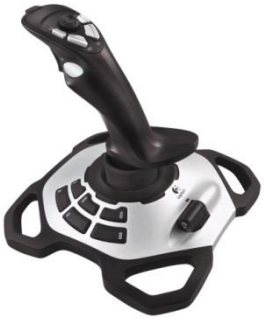

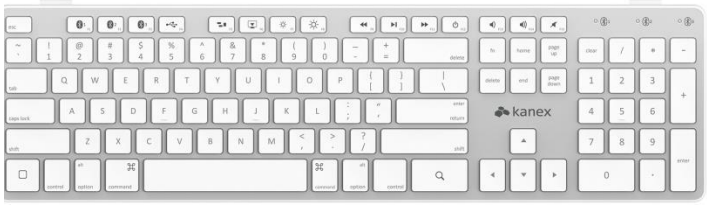


**Name** **Device Type** **Name** **Device Type**

SAMPLE

**Question 2.** **(4 marks)**

Draw a sketch of a computer system.

**Question 3.** **(8 marks)**

Computer storage is broadly categorised as Primary and Secondary Storage. Identify the storage types for the following and identify the features of each in the storing of data.

**SD card**

Storage Type: _____

Features: _____

_____

_____

**L3 Cache**

Storage Type: _____

Features: _____

_____

_____

**CMOS**

Storage Type: _____

Features: _____

_____

_____

**Solid state hard drive**

Storage Type: _____

Features: _____

_____

_____

SAMPLE

**Question 4.** **(1 mark)**

Mike's hard drive is 500 MB in size, how many Gigabytes is this?

_____

_____

**Question 5.** **(1 mark)**

Re-order these storage capacities from smallest to largest.

- gigabyte
- bit
- terabyte
- byte
- kilobyte
- megabyte

_____

**Question 6.** **(2 marks)**

The Central Processing Unit (CPU) is made up of a number of components, which include the Control Unit, the Arithmetic Logic Unit and Registers. Define the type of memory (primary or secondary) **registers** are and describe the information that they hold.

Type of memory: _____

Information it holds: _____

_____

**Question 7.** **(2 marks)**

Inside Emma's computer, dust has built up heavily around the processor fan. Her computer has begun to switch off suddenly when it has been on for a while. Explain why this is most likely happening

_____

_____

_____

SAMPLE

**Question 8.** **(4 marks)**

a. Information from the *TreeSaver* charity volunteers and employees is always recorded. A large foresting company has a court order to collect the information of protesters it knows are members of the *TreeSaver charity*. The volunteers and employees gave their information to *TreeSaver* in 'good faith'. Giving employee and volunteer information is not illegal because of the court order, but what ethical issue does this present for *TreeSaver.*

(2 marks)

b. *TreeSaver* has recently suffered an attack by hackers on its' computer system. *TreeSaver* fears that the personal data of employees and volunteers has been compromised in the attack. Describe 2 things *TreeSaver* now has to do. (2 marks)

SAMPLE

**Question 9.** **(3 marks)**

Describe what occurs in the following stages of the Systems Development Life Cycle (SDLC).

Analysis _____

_____

_____

_____

Development _____

_____

_____

Implementation: _____

_____

_____

**Question 10.** **(3 marks)**

In the diagram below, number the stages of the boot process from 1 to 7 in order (one has been done for you already).

| **Boot stage** | **Number** |
|---|---|
| The power supply sends a signal to the components in the system unit. | |
| The operating system loads configuration information, may request user information (eg username and password), start several background processes and display the desktop on the screen. | |
| The BIOS may look for system files on a USB flash drive or CD or hard disk. | **5** |
| The system files and the kernel (core) of the operating system are loaded into memory (RAM) from secondary storage. | |
| The processor finds the ROM chip that contains the BIOS (basic input/output system). | |
| The BIOS performs the POST (power-on self test) which checks components such as the mouse, keyboard, and adapter cards. | |
| The results of the POST are compared with data in a CMOS (complementary metal oxide semiconductor) chip. | |

SAMPLE

**Question 11.** **(2 marks)**

Newman College has many different computers with different operating systems and different applications installed.

Explain how creating a SOE would be beneficial for the school?

_____

_____

_____

**Question 12.** **(4 marks)**

List the 4 steps that the central processing unit uses to perform each instruction.

_____

_____

_____

_____

_____

_____

**Question 13.** **(2 marks)**

Biometrics uses unique identifiable attributes of people for identification, for example a person's finger print. What is an advantage of using biometrics for a business?

_____

_____

**Question 14.** **(2 marks)**

Define data decryption

_____

_____

SAMPLE

**Question 15.** **(2 marks)**

Explain why public key encryption may be used instead of private key encryption when communicating over the internet?

_____

_____

**Question 16.** **(2 marks)**

SDLC and Prototyping are two types of system development methodology used to structure, plan, and control the process of developing an information system. Which method would you prefer to use if you were developing a system and why?

_____

_____

_____

_____

_____

_____

**Question 17.** **(2 marks)**

There are 4 steps involved to complete a project in project management. Choose 2 steps from the list below and write down one task involved during each of the steps.

PLAN, BUDGET, SCHEDULE, TRACK

_____

_____

_____

_____

_____

_____

SAMPLE

## SECTION TWO - EXTENDED ANSWERS [60 MARKS]

### Question 18. (15 marks)

tblCountry : Table

| CountryID | CountryName | CountryAreaSqKm | Population | CapitalCity | Government | fContinentID | Flag |
|---|---|---|---|---|---|---|---|
| 1 | Zambia | 753,000 | 10,000,000 | Lusaka | Republic | 1 | Picture |
| 2 | Brazil | 8,511,965 | 184,101,019 | Brasilia | Federative republic | 7 | Picture |
| 3 | Australia | 7,686,850 | 19,913,114 | Canberra | Democratic, federal-state system | 4 | Picture |
| 4 | China | 9,596,960 | 1,298,847,624 | Beijing | Communist state | 2 | Picture |
| 5 | Canada | 9,976,140 | 32,507,874 | Ottawa | Confederation with parliamentary democracy | 6 | Picture |
| 6 | Norway | 324,220 | 4,574,560 | Oslo | Constitutional monarchy | 5 | Picture |

a. Use the table shown above to determine the most appropriate data type for each of the following fields. (2 marks)

CountryID _____ Population _____

Government _____ Photo _____

b.

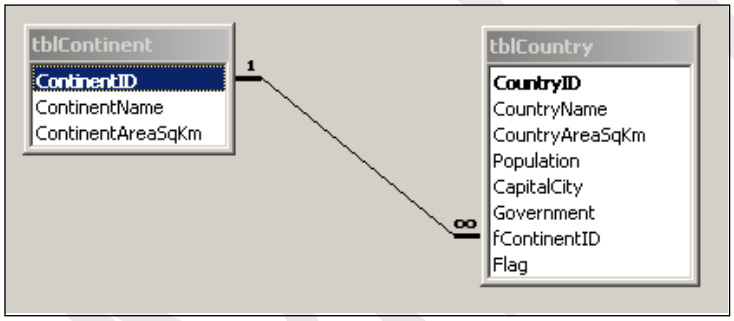

Use this diagram to answer the following questions. (4 marks)

i. Write the name of the table which is on the primary side of the relationship.

_____

ii. Explain how you know which table is on the primary side and which table is on the related side.

_____

_____

iii. Which table takes priority of data to be entered first, primary side or the related side? Why?

_____

_____

c. List the primary keys for the tables. (1 mark)

tblCountry _____

tblContinent _____

d. Explain 2 purposes (or uses) of a form. (2 marks)

_____

_____

e. Explain the purpose of a report. (1 mark)

_____

_____

f. List one difference between a filter and a query? (1 mark)

_____

_____

Use the tables below to answer the following questions.

tblContinent : Table

| ContinentID | ContinentName | ContinentAreaSqKm |
|---|---|---|
| 1 | Africa | 31,000,000 |
| 2 | Asia | 45,000,000 |
| 3 | Antartica | 13,000,000 |
| 4 | Australia | 8,000,000 |
| 5 | Europe | 10,000,000 |
| 6 | North America | 24,000,000 |
| 7 | South America | 18,000,000 |

tblCountry : Table

| CountryID | CountryName | CountryAreaSqKm | Population | CapitalCity | Government | fContinentID | Flag |
|---|---|---|---|---|---|---|---|
| 1 | Zambia | 753,000 | 10,000,000 | Lusaka | Republic | 1 | Picture |
| 2 | Brazil | 8,511,965 | 184,101,019 | Brasilia | Federative republic | 7 | Picture |
| 3 | Australia | 7,686,850 | 19,913,114 | Canberra | Democratic, federal-state system | 4 | Picture |
| 4 | China | 9,596,960 | 1,298,847,624 | Beijing | Communist state | 2 | Picture |
| 5 | Canada | 9,976,140 | 32,507,874 | Ottawa | Confederation with parliamentary democracy | 6 | Picture |
| 6 | Norway | 324,220 | 4,574,560 | Oslo | Constitutional monarchy | 5 | Picture |

g. Write the name of the foreign key field. (1 mark)

_____

h. What is the purpose of a foreign key? (1 mark)

_____

_____

SAMPLE

i. Explain what will happen if you try and add the following data to the Country table. Make sure you use the previous tables to help you with your explanation. (2 marks)

| CountryID | CountryName | CountryAreaSqKm | Population | Capital City | Government | FContinentID | Flag |
|---|---|---|---|---|---|---|---|
| 7 | New Zealand | 268,680 | 4,239,300 | Wellington | Parliamentary democracy | 9 | Picture |

_____

_____

**Question 19.** **(16 marks)**

Windy West Car Hire is a small business whose owners want to improve its efficiency and they have contacted you to analyse how their system operates.

a. The Windy West Car Hire owners have been told they need to use a System Development Life Cycle (SDLC) to create their new system. You have been given the six stages but they have been scrambled. Place them in order by using the numbers 1–6 (3 marks)

| Stage Name | Order number |
|---|---|
| Design | |
| Evaluation and maintenance | |
| Preliminary analysis | |
| Implementation | |
| Analysis | |
| Development | |

SAMPLE

The following description describes how vehicles are hired out in the current system:

When a customer wishes to hire a vehicle, they go online to the business's website and search the vehicle database for availability of the type of car they want to hire. The customer makes a note of the car ID and then contacts the office.

The receptionist records the hire details by:

- Getting from the customer;
  - customer's name, home address, driver's license number and credit card details
  - the car ID and the length of time they wish to hire it for.
- entering the customer's details into the customer database and getting a customer ID from the database.
- The customer ID and car ID are entered into the hiring file.

The receptionist calculates the cost of the hire by

- Using the carID to get the car type and rate from the vehicle database
- Multiplying the car rate with the length of hire

She tells the customer the total cost of the hire then uses the customer's credit card details to make an electronic transaction for the full hire amount via the EFTPOS machine to the bank. The bank receipt number is then entered into the hiring file.

(b) List two entities referred to in the description. (2 marks)

_____

(c) List two data stores referred to in the description. (2 marks)

_____

(d) List two processes referred to in the description. (2 marks)

_____

(e) List two data flows referred to in the description. (2 marks)

_____

_____

SAMPLE

(f)

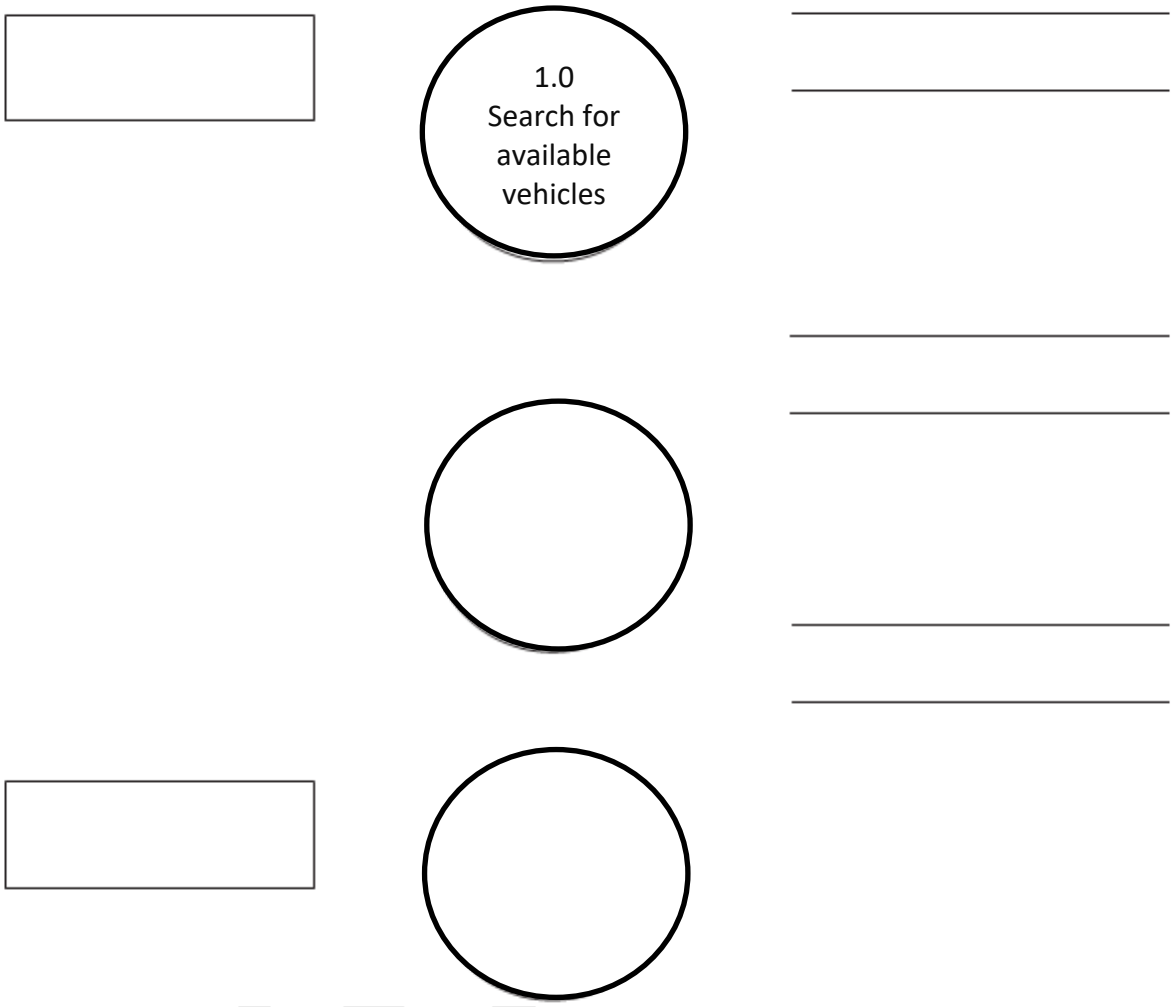

Windy West Car Hire has been presented with the following partially completed Level 0 Data Flow Diagram (DFD). Complete the data flow diagram. (5 marks)

**Question 20.** **(8 marks)**

The data below is part of the hiring datastore that is kept on a spreadsheet by Windy West Car Hire. The following notes describe the process.

When the vehicle is hired, the hirer's first name, the car type, the number of days for which it is initially hired and the number of kilometres on the odometer at the start of the hire are entered into the spread sheet.

- A VLookup function uses the car type to return a value for hire cost per day, which is used to calculate the total cost for basic car hire.

When the car is returned the following actions occurs:

- the final kilometre reading is entered into the spread sheet
- the total kilometres travelled is calculated
- A VLookup function returns the car type cost per day
- A formula is used to calculate the total hire cost. Worked examples have been provided

| | A | B | C | D | E | F | G | H | I | J | K |
|---|---|---|---|---|---|---|---|---|---|---|---|
| 1 | **Hirer** | **Car type** | **Days hired** | **Car type hire cost per day ($)** | **Total cost for basic car hire ($)** | **Start kilometres** | **Final kilometres** | **Total kilometres travelled** | **Car type cost per kilometre** | **Total kilometre cost ($)** | **Total hire cost ($)** |
| 2 | Harold | sedan | 3 | 35.00 | 105.00 | 12900 | 13201 | 301 | 1.00 | 301.00 | 406.00 |
| 3 | Ahmed | wagon | 1 | 40.00 | 40.00 | 21909 | 22309 | 400 | 1.25 | 500.00 | 540.00 |
| 4 | Greg | people mover | 4 | 65.00 | 260.00 | 15191 | 15775 | 584 | 2.25 | 1314.00 | 1574.00 |
| 5 | Khang | ute | 2 | 37.50 | 75.00 | 8321 | 8707 | 386 | 3.25 | 1254.50 | 1329.50 |
| 6 | Ben | wagon | 2 | 40.00 | 80.00 | 2235 | 2572 | 337 | 1.25 | 421.25 | 501.25 |
| 7 | Jill | sedan | 1 | 35.00 | 35.00 | 25009 | 25336 | 327 | 1.00 | 327.00 | 362.00 |
| 8 | | | | | | | | | | | |
| 9 | | | | | | | | | | | |
| 10 | | **Per Day Cost** | | | | | | | | | |
| 11 | | **Car type** | **Car hire cost per day ($)** | | | | | | | | |
| 12 | | sedan | 35.00 | | | | | | | | |
| 13 | | wagon | 40.00 | | | | | | | | |
| 14 | | people mover | 65.00 | | | | | | | | |
| 15 | | ute | 37.50 | | | | | | | | |
| 16 | | | | | | | | | | | |
| 17 | | | | | | | | | | | |

The following formulas need to be supplied.
(Do not attempt to calculate any answers, as only the formulas are required.)

a) Write the formula for Cell H2 that calculates the total kilometres travelled. (1 mark)

_____

b) Write the formula for Cell E2 that calculates the total cost for basic car hire. (1 mark)

_____

c) Complete the VLookUp function below to calculate the car type cost per day value into Cell D2. (2 marks)

=VLookUp (

d) In spread sheets, what does a formula always start with? (1 mark)

_____

Windy West Car Hire wants to convert its spreadsheet into a database. Part of the change requires that all data types match between the two systems.

e) Explain the term data type. (1 mark)

_____

_____

f) What data type is being used in Cell A2? (1 mark)

_____

g) What data type is being used in Cell F2? (1 mark)

_____

SAMPLE

**Question 21.** **(6 marks)**

| Angler-PK | AName | Aphone | AAddress | DDOB |
|---|---|---|---|---|
| 1 | John | (08)93770666 | 10 William St Canning | 1/01/1988 |
| 2 | James | (08)93770777 | 10 Bentley Dr Bentley | 11/11/2000 |
| 3 | Will | (08)62776666 | 42b Reid Prom Perth | 22/03/1999 |

**Diagram 1**

a. Refer to Diagram 1 (shown above) to determine the best data type for each of these fields. (4 marks)

Angler-PK: _____

APhone: _____

AName: _____

ADOB: _____

b.

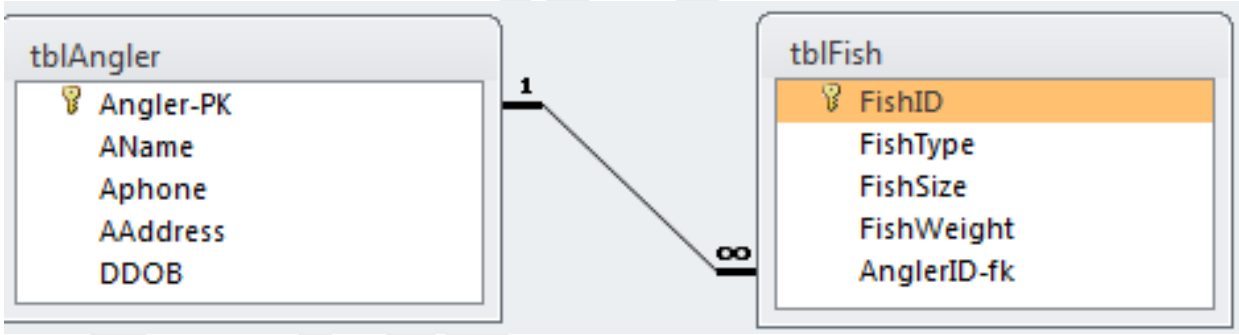

**Diagram 2**

Use examples from Diagrams 1 and 2 to help explain the following database terms: (2 marks)

Record _____

_____

_____

_____

Relationship _____

_____

_____

_____

SAMPLE

**Question 22.**

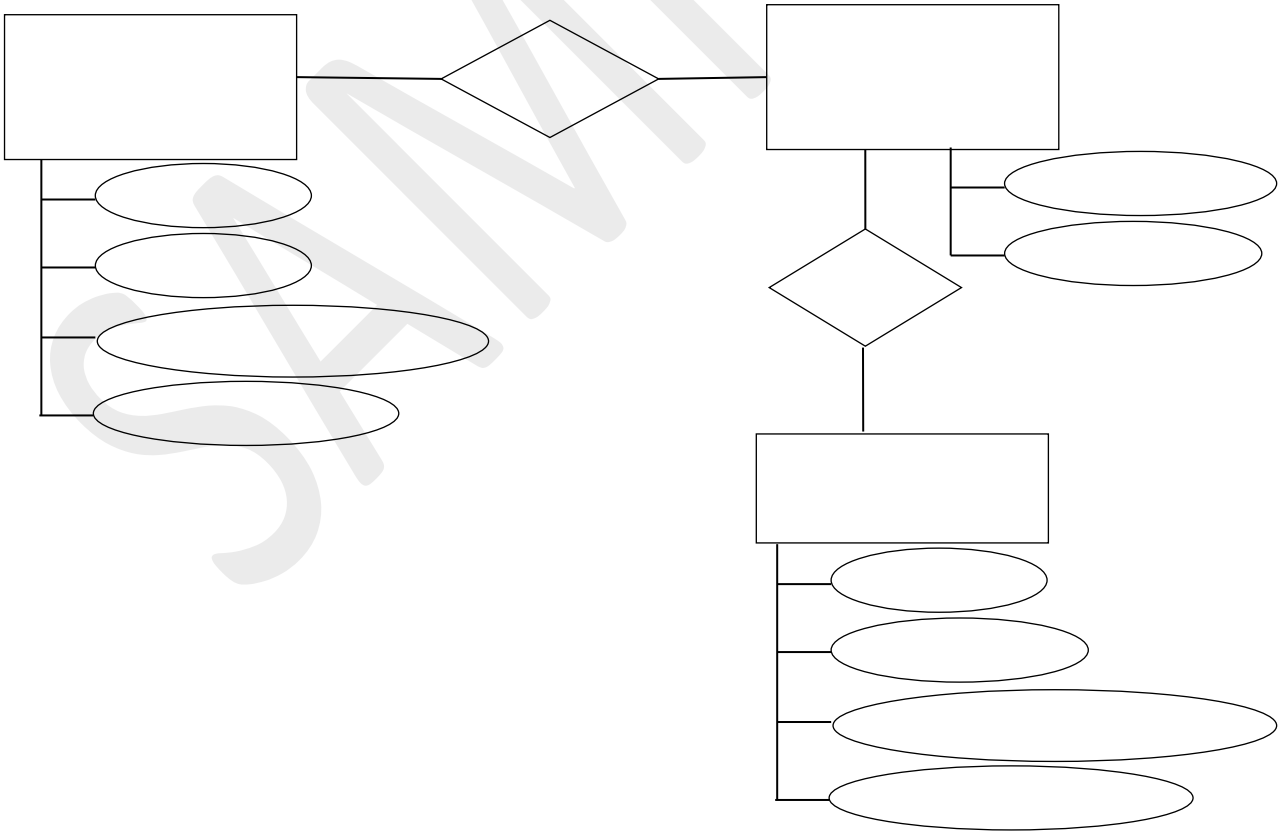

**(8 marks)**

Draw the Entity Relationship Diagram (ERD) to show the relationships between a student borrowing books from the library. (A student can borrow many books and a book and be borrowed by many students.

**Resolve the M:N relationahip. Relationship**

a. **Cardinality** – Relationship type

b. Underline all the primary keys including one primary **composite key**

**End of Section 2**

**END OF EXAM**



SAMPLE